For this week's spellings...

we are looking at spelling the phoneme /ee/ with the digraph 'ey'.

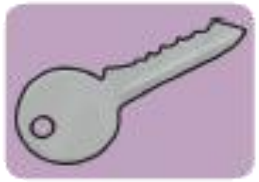

key

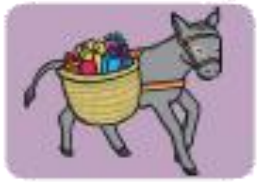

donkey

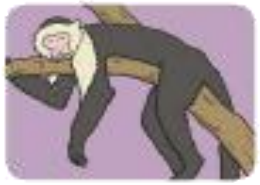

monkey

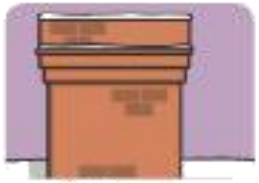

chimney

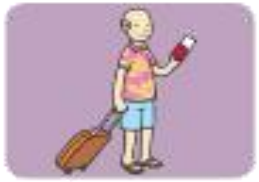

journey

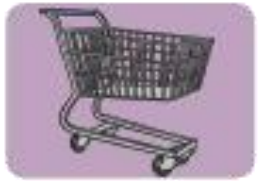

trolley

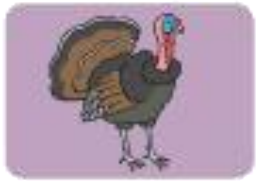

turkey

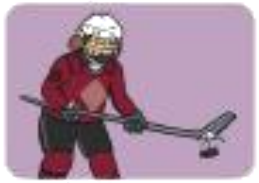

hockey

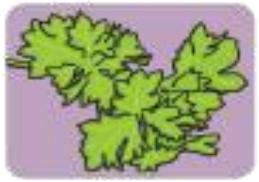

parsley

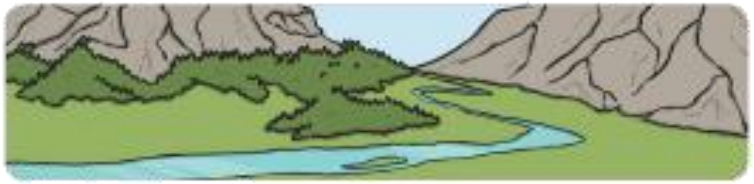

valley

twinkl

www.twinkl.co.uk

Reading:

Read each chapter of the ***'Wolf's New Friends'*** on Serial Mash and complete the tasks next to each chapter.

First log in to your Welearn365 account at http://www.welearn365.com/ (don't go directly to purplemash.com)

Then Purple Mash -> home -> Serial Mash -> Diamonds -> Wolf's New Friends.

Year 2 Summer Term 1

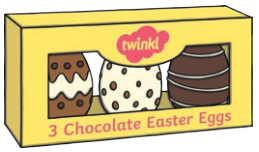

a

Circle the conjunction in each of these sentences.

The chocolate eggs melted when she left them out in the sun.

We were wondering if we would have a surprise.

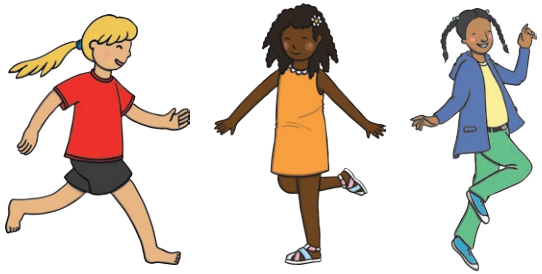

b

Write these verbs in the past tense:

run **hop** **skip**

_____

_____

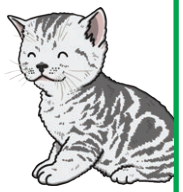

c

Underline the expanded noun phrases.

They were selling some cute, fluffy kittens.

The wild, striped tigers were running free.

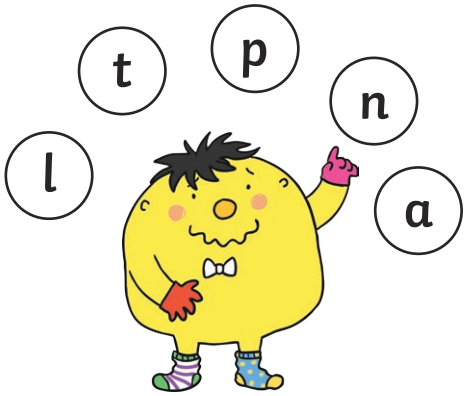

d

Which year 2 common exception word has Mr Whoops been juggling with?

_____

e

Find the hidden words.

badge	j	j	a	c	k	e	t
fudge	a	d	j	u	f	f	m
village	c	t	d	u	f	f	f
giraffe	t	s	u	j	d	a	u
jacket	e	g	d	a	b	r	d
adjust	t	o	c	o	i	i	g
	v	i	l	l	a	g	e

f

Use the picture clues to write the compound words.

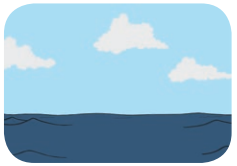

+

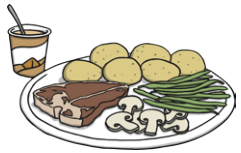

_____

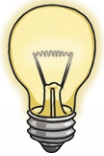

+

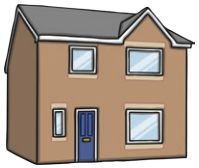

_____

Year 2 Summer Term 1 **Answers**

a

Circle the conjunction in each of these sentences.

The chocolate eggs melted when she left them out in the sun.

We were wondering if we would have a surprise.

b

Write these verbs in the past tense:

run **hop** **skip**

ran

hopped

skipped

c

Underline the expanded noun phrases.

They were selling some <u>cute, fluffy kittens</u>.

The <u>wild, striped tigers</u> were running free.

d

Which year 2 common exception word has Mr Whoops been juggling with?

plant

e

Find the hidden words.

badge	j	j	a	c	k	e	t
fudge	a	d	j	u	f	j	m
village	c	t	d	u	f	j	f
giraffe	t	s	u	j	d	a	u
jacket	e	g	d	a	b	r	d
adjust	t	o	c	o	i	l	g
	v	i	l	l	a	g	e

f

Use the picture clues to write the compound words.

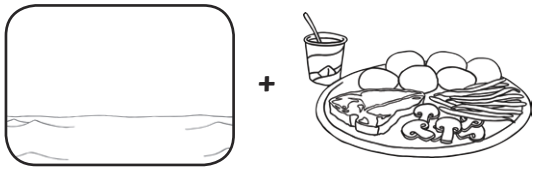

seafood

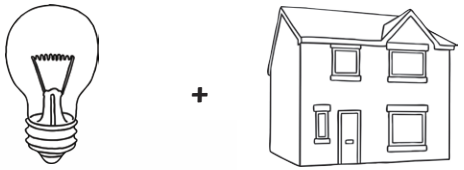

lighthouse

Year 2 Maths Activity Mat

②

Section 1

Use the correct sign **< or >** to make these true:

15 ☐ 20 13 ☐ 8

Section 2

What are the missing numbers?

0	5	10			25	30	

Section 3

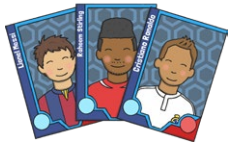

Billy has 34 football cards. Max has 22 more. How many cards has Max got?

☐

Section 4

Which number is the odd one out? Explain how you know.

18 **26** **15** **82** **74**

.....

.....

Section 6

Dance class starts at half past 9. It takes half an hour to get there. What time does Kim need to set off, to get there on time?

☐

Section 5

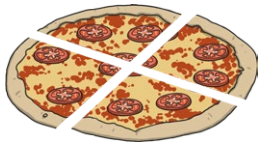

Kate eats $\frac{1}{4}$ of a pizza. What fraction of the pizza is left?

☐

Section 7

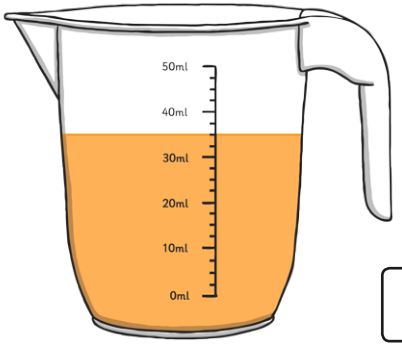

How much juice is in the jug?

☐

Section 8

Are these correct? If not, can you make them right?

12 + 52 = 74

106 – 13 = 91

48 – 15 = 33

Year 2 Maths Activity Mat: 2

Answers

Section 1

Use the correct sign **< or >** to make these true:

15 **<** 20 13 **>** 8

Section 2

What are the missing numbers?

0	5	10	**15**	**20**	25	30	**35**

Section 3

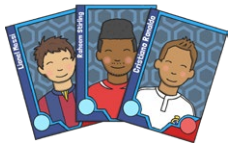

Billy has 34 football cards. Max has 22 more. How many cards has Max got?

56

Section 4

Which number is the odd one out? Explain how you know.

18 **26**

15

82 **74**

15 because it is an odd number.

Section 6

Dance class starts at half past 9. It takes half an hour to get there. What time does Kim need to set off, to get there on time?

9 o'clock

Section 5

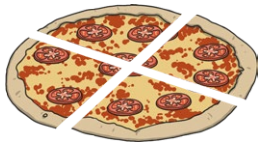

Kate eats $\frac{1}{4}$ of a pizza. What fraction of the pizza is left?

$\frac{3}{4}$

Section 7

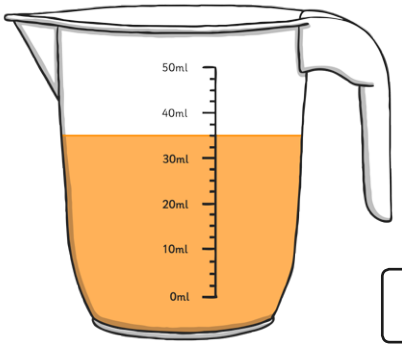

How much juice is in the jug?

35ml

Section 8

Are these correct? If not, can you make them right?

12 + 52 = 74

No, 12 + 52 = 64

106 – 13 = 91

No, 106 - 13 = 93

48 – 15 = 33

Yes