For this week's spellings...

we are looking at spelling the phoneme /u/ with 'o'.

other

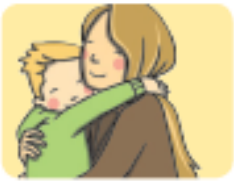

mother

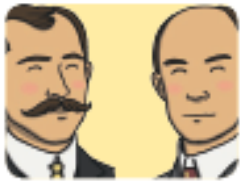

brother

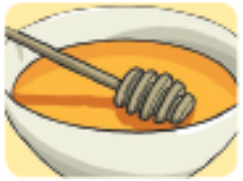

honey

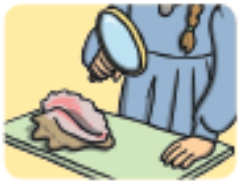

discover

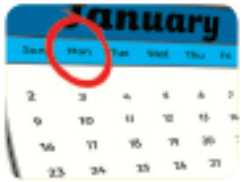

Monday

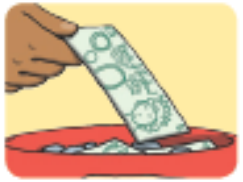

money

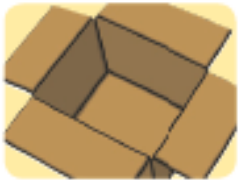

nothing

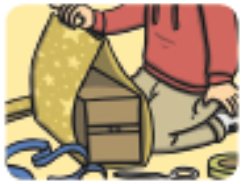

cover

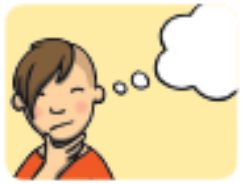

wonder

twinkl

www.twinkl.co.uk

Reading:

Read each chapter of the ***'Ned and the Three Bears'*** on Serial Mash and complete the tasks next to each chapter.

Purple Mash -> home -> Serial Mash -> Diamonds -> Ned and the Three Bears.

Year 2 Summer Term 1

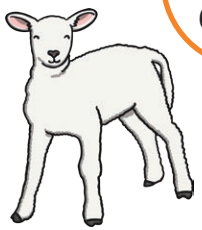

a

Draw three lines to name the types of sentences.

What lovely little lambs skipping about! — question

There are two beautiful lambs. — exclamation

Do you like them? — statement

b

Circle the correct homophone for each picture.

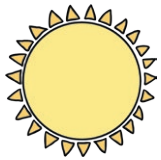

son / sun

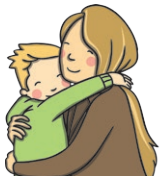

son / sun

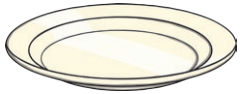

ate / eight

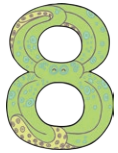

ate / eight

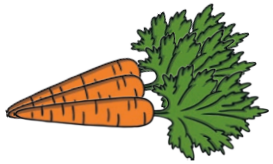

c

Underline the adjectives in this sentence.

Joseph thought the crunchy, orange carrots looked delicious.

d

Change these words into nouns by adding the suffix **–er** or **–ness.**

hike **happy**

Remember, you may need to make changes.

_____

_____

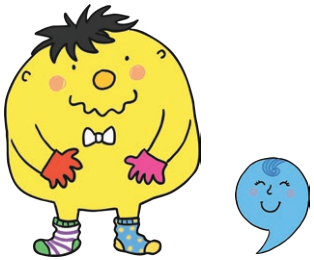

e

Oops, Mr Whoops has made two punctuation mistakes. Help him by correcting his comma and apostrophe.

Esme Zeba, and, Z'ebas dog travelled on the train on Thursday.

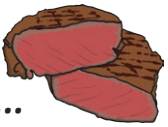

f

Extend this sentence using the conjunction 'but'. Write the whole new sentence in full.

The steak was on the floor...

_____

_____

_____

_____

Year 2 Summer Term 1 **Answers**

a

Draw three lines to name the types of sentences.

What lovely little lambs skipping about!

There are two beautiful lambs.

Do you like them?

question

exclamation

statement

b

Circle the correct homophone for each picture.

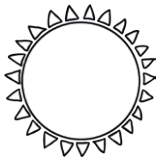

son / **sun**

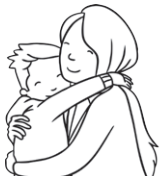

son / sun

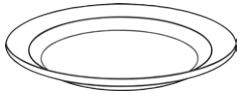

ate / eight

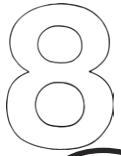

ate / **eight**

c

Underline the adjectives in this sentence.

Joseph thought the <u>crunchy</u>, <u>orange</u> carrots looked <u>delicious</u>.

d

Change these words into nouns by adding the suffix **–er** or **–ness.**

hike **happy**

Remember, you may need to make changes.

hiker

happier / happiness

e

Oops, Mr Whoops has made two punctuation mistakes. Help him by correcting his comma and apostrophe.

Esme, Zeba and Zeba's dog travelled on the train on Thursday.

f

Extend this sentence using the conjunction 'but'. Write the whole new sentence in full.

The steak was on the floor...

Answers will vary.

The extended sentence must include the starter words spelt correctly, use 'but' and make sense.

Year 2 Maths Activity Mat

Section 1

Find the missing numbers:

25 + ☐ = 100

☐ + 52 = 100

Section 2

What's my number?

? ? ? ?

I have 2 digits.

I am even.

My tens digit is half of 16.

My ones digit is between 3 and 6.

Section 3

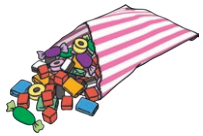

I have 42 sweets and I share them between my 2 friends. How many will they each have?

Section 4

Make £2.30 using the fewest number of coins.

Section 5

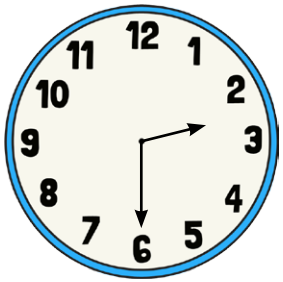

What time is the clock showing?

Section 6

Write these numbers in words:

251

.....

310

.....

446

.....

Section 7

Write down 2 facts about triangles.

.....

.....

.....

.....

.....

Section 8

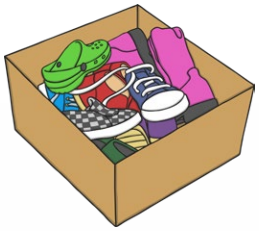

I have 12 shoes. I want to put each pair into its own box. How many boxes will I need?

Year 2 Maths Activity Mat: 1

Answers

Section 1

Find the missing numbers:

25 + **75** = 100

48 + 52 = 100

Section 2

What's my number?

? ? ? ?

I have 2 digits.

I am even.

My tens digit is half of 16.

My ones digit is between 3 and 6.

84

Section 3

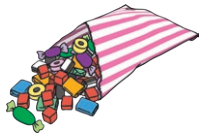

I have 42 sweets and I share them between my 2 friends. How many will they each have?

21

Section 4

Make £2.30 using the fewest number of coins.

£2, 20p, 10p

Section 5

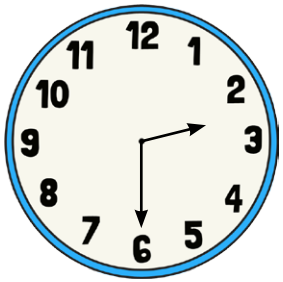

What time is the clock showing?

2.30/half past 2

Section 6

Write these numbers in words:

251

Two hundred and fifty-one

310

Three hundred and ten

446

Four hundred and forty-six

Section 7

Write down 2 facts about triangles.

Accept any 2 accurate facts

about triangles

e.g. they have 3 corners;

they have 3 sides

Section 8

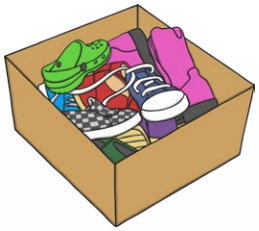

I have 12 shoes. I want to put each pair into its own box. How many boxes will I need?

6