For this week's spellings...

we are looking at spelling the sounds /igh/ and /oa/ with 'i-e' and 'o-e'.

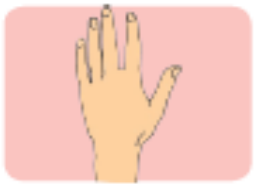

five

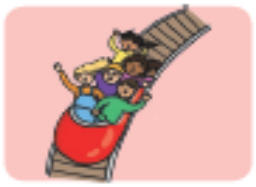

ride

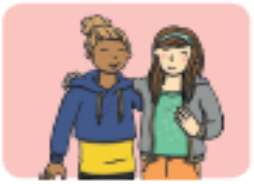

like

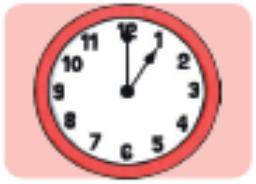

time

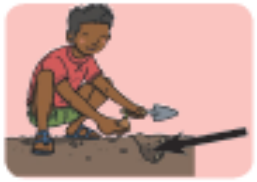

hole

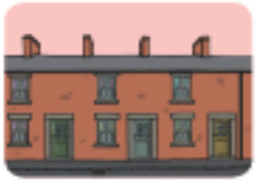

home

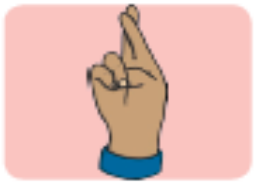

hope

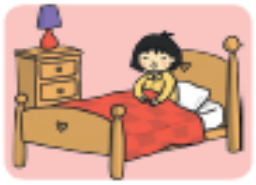

woke

those

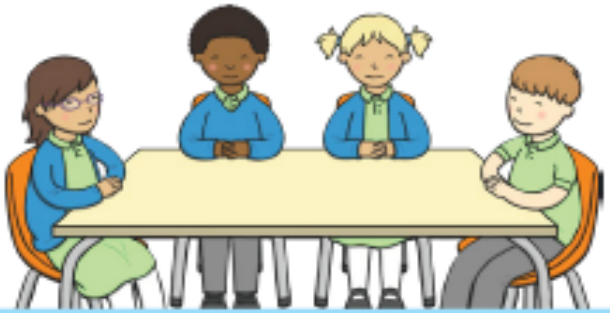

side

Reading:

The 'Oxford Owl for Home' website (Click here) has a free library of tablet friendly e-books.

The Oxford Level is the same level as we use in school and for our home reading scheme. If you are not sure what level your child is on, check their home reading diary, or e-mail the school.

Choose 2 new books to read this week.

Year 1 Summer Term 1 **SPaG Mat**

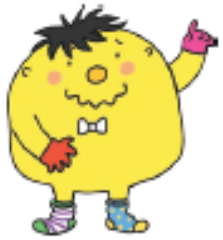

a

Which year 1 common exception word has Mr Whoops been juggling with?

_____

d i a s

b

Practise writing these spellings.

just _____

help _____

put _____

don't _____

c

Tick the correct sentence.

Can I sit there with you! ☐

Can I sit there with you? ☐

can I sit there with you. ☐

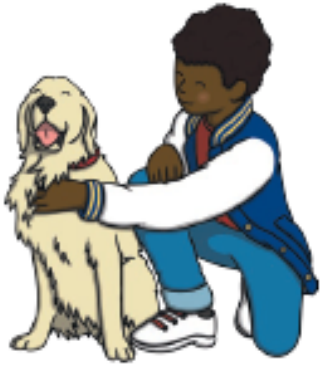

d

Write these two sentences again, but as one sentence, joining them with 'and'.

I can see a little dog. I like it.

_____

_____

e

Circle the words you think should have a capital letter.

car beth smart

higher manchester

f

Tick **two** words that can have '-ing' added to the end to make a new word.

park ☐

there ☐

from ☐

yell ☐

Year 1 Summer Term 1 **Answers**

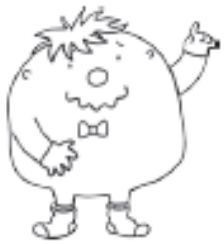

a

Which year 1 common exception word has Mr Whoops been juggling with?

said

d i a s

b

Practise writing these spellings.

just **just just just just just just just**

help **help help help help help help**

put **put put put put put put put put**

don't **don't don't don't don't don't**

Optional – follow your school's handwriting policy.

c

Tick the correct sentence.

Can I sit there with you! ☐

Can I sit there with you? ☑

can I sit there with you. ☐

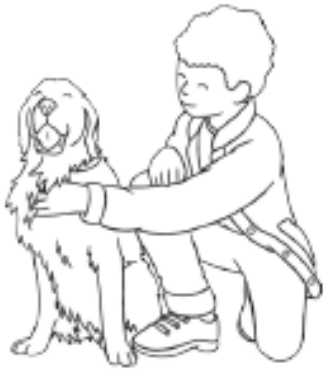

d

Write these two sentences again, but as one sentence, joining them with 'and'.

I can see a little dog. I like it.

I can see a little dog and I like it.

e

Circle the words you think should have a capital letter.

car (beth) smart

higher (manchester)

f

Tick **two** words that can have '-ing' added to the end to make a new word.

park ☑

there ☐

from ☐

yell ☑

Year 1 Maths Activity Mat

③

Section 1

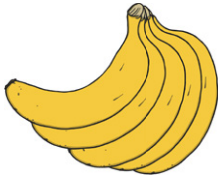

These bananas come in bunches of 5.

How many bananas are there in 4 bunches?

Section 2

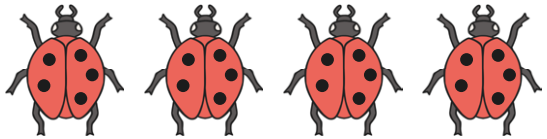

☐ × 5 = ☐

Section 3

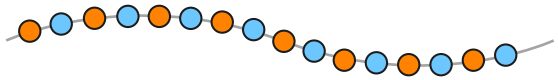

Count the beads and write the number.

Section 4

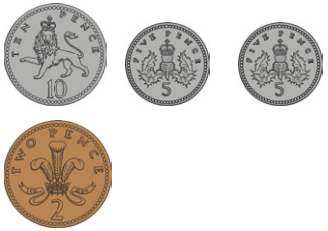

I lose 5p.

How much money have I got left?

Section 5

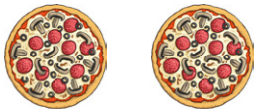

Cut both pizzas into quarters.

How many quarters altogether?

Section 6

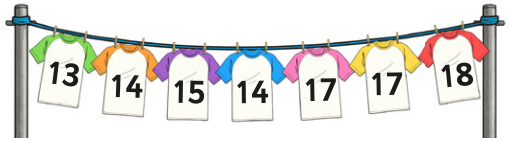

Order these numbers correctly.

Section 7

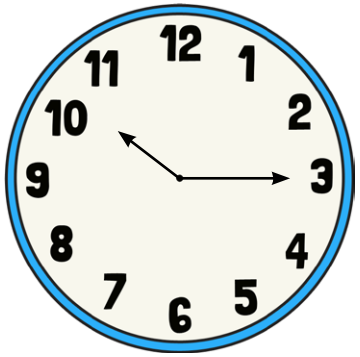

What time is it? Circle the correct time.

10 o'clock Quarter past 10 Quarter to 10

Section 8

Write 4 pairs of numbers that make 100.

0 + ☐

☐ + 70

100

☐ + 20

50 + ☐

twinkl.co.uk

Year 1 Maths Activity Mat: 3

Answers

Section 1

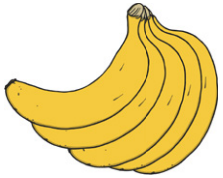

These bananas come in bunches of 5.

How many bananas are there in 4 bunches?

20

Section 2

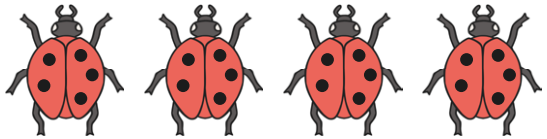

4 × 5 = **20**

Section 3

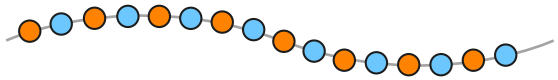

Count the beads and write the number.

16

Section 4

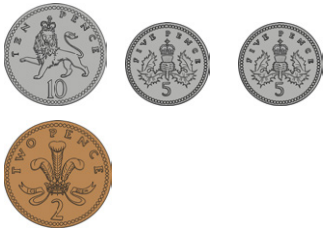

I lose 5p.

How much money have I got left?

17p

Section 5

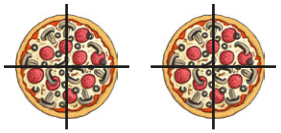

Cut both pizzas into quarters.

How many quarters altogether?

8

Section 6

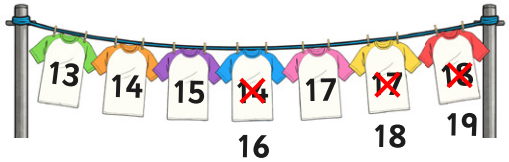

Order these numbers correctly.

Section 7

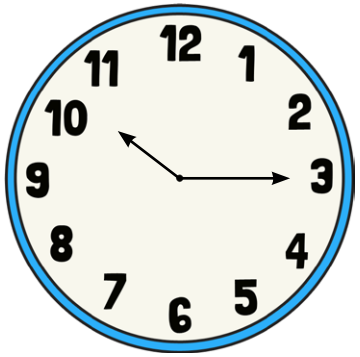

What time is it? Circle the correct time.

10 o'clock (Quarter past 10) Quarter to 10

Section 8

Write 4 pairs of numbers that make 100.

0 + **100**

30 + 70

100

50 + **50**

80 + 20

twinkl.co.uk